Name: _____ Class: _____ Date: _____

Revision 1

1 Count and write the numbers.
Match.

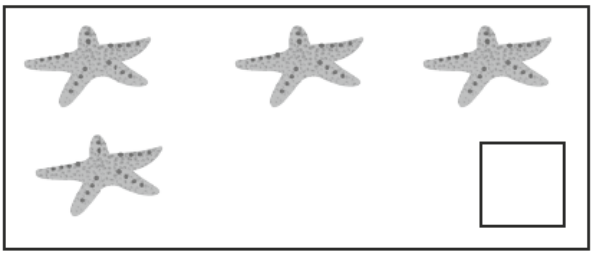

seven

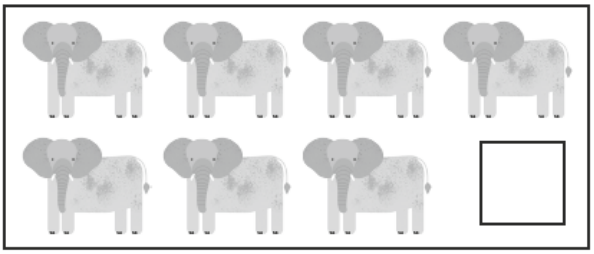

ten

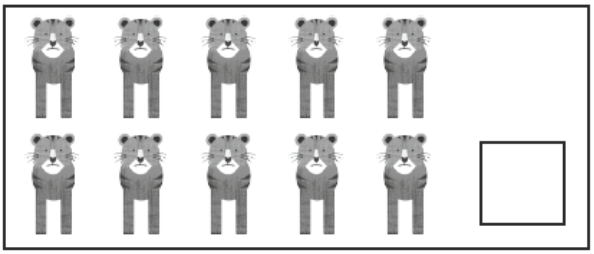

four

2

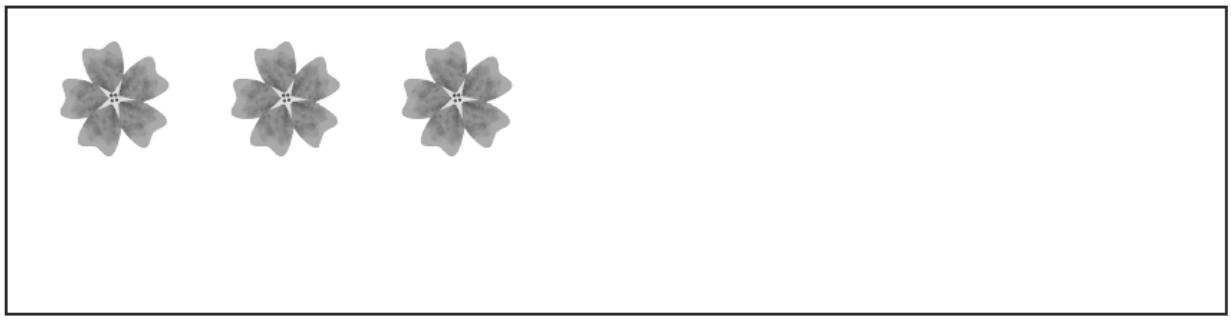

A vase has 9 flowers.
Draw the missing flowers.

3 Compare with **more** or **fewer**.

(a)

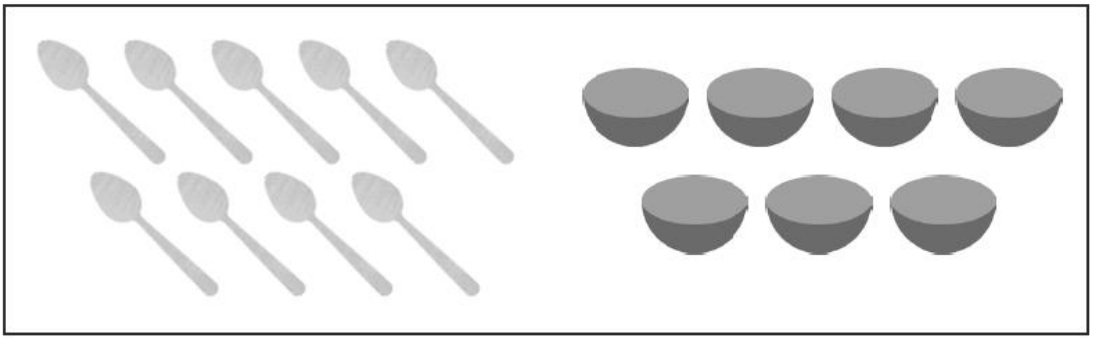

There are _____ spoons than bowls.

(b)

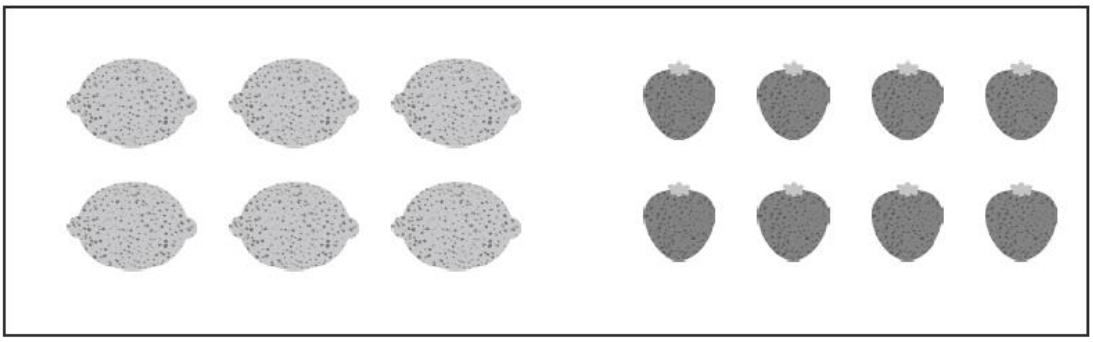

There are _____ lemons than strawberries.

(c)

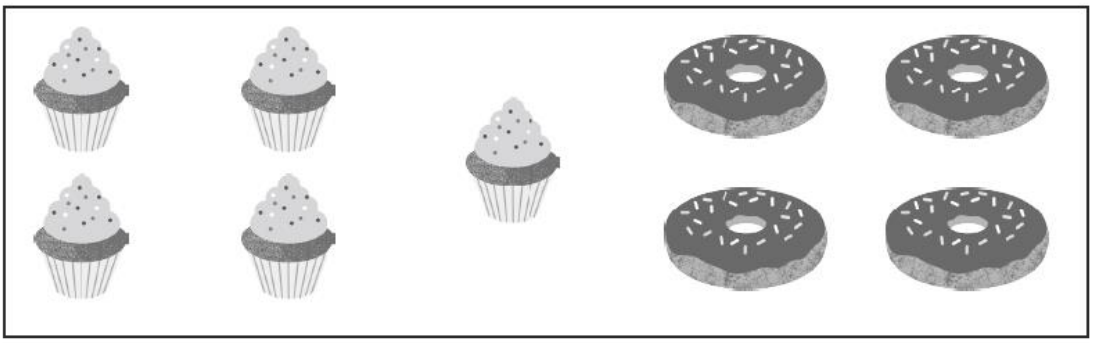

There are _____ cupcakes than doughnuts.