Name: _____ Class: _____ Date: _____

Worksheet 5

Writing Algebraic Expressions

1 Write an algebraic expression to describe the rule.

(a)

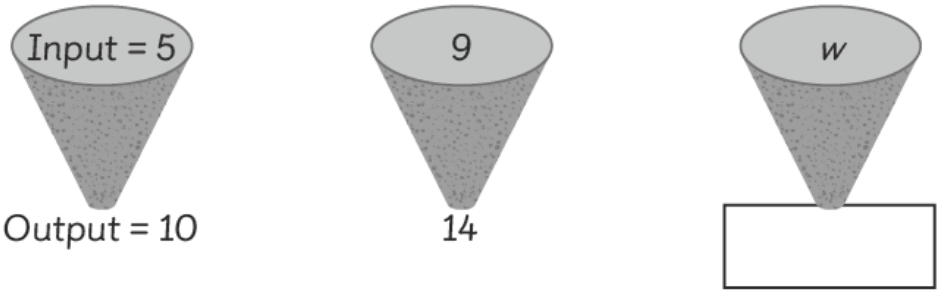

(b)

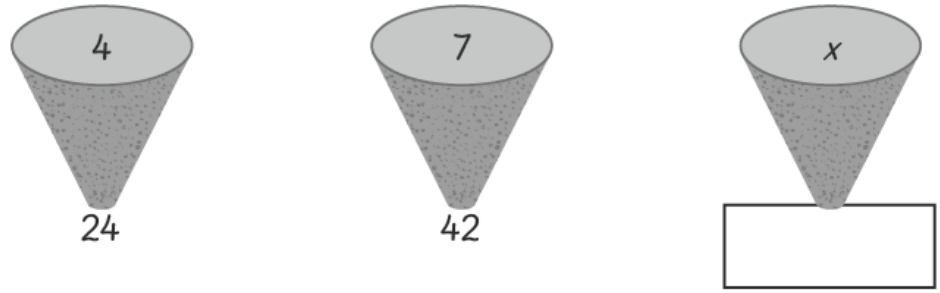

(c)

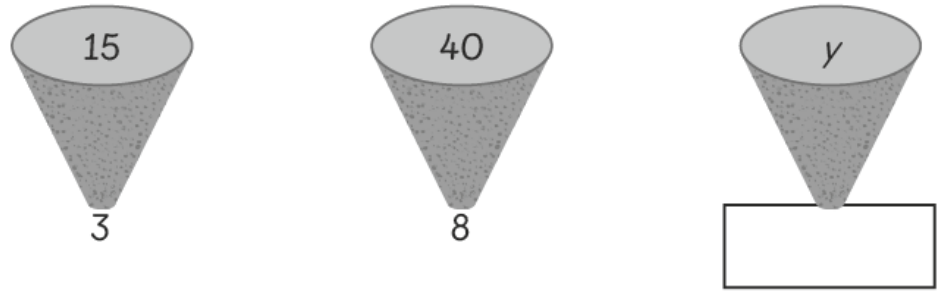

(d)

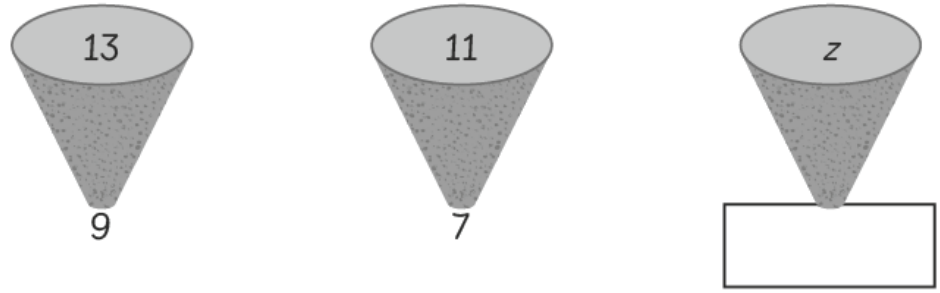

Copyright © 2014 Maths — No Problem! and produced in collaboration with Shing Lee Publishers Pte Ltd.

2 Write the algebraic expression in terms of y.

(a) 5 more than y

(b) 4 less than y

(c) 6 times y

(d) half of y

3 baked y trays of cookies. baked 3 more trays of cookies than baked. Write an algebraic expression to show the number of trays of cookies baked.

4 has z metal paper clips. She has twice as many paper clips as has. Write an algebraic expression to show the number of paper clips has.

Copyright © 2014 Maths — No Problem! and produced in collaboration with Shing Lee Publishers Pte Ltd.