The children in Class 5 were asked what their favourite sports were.

Fill in the missing information to complete the Pictogram.

Favourite sport		Total
Football	☺ ☺ ☺ ☺ ☺	12
Tennis	☺ ☺	
Basketball		
Netball		
Hockey		
Rugby	☺ ☺ ☺ ☺	

☺ = 2 children

12 children like football.

14 children like netball.

8 children like tennis.

4 children like hockey.

16 children like basketball.

20 children like rugby.